Name Date

ADDITION SENTENCES TO 10 SHEET 4

Write the addition sentence that matches each picture.

1) 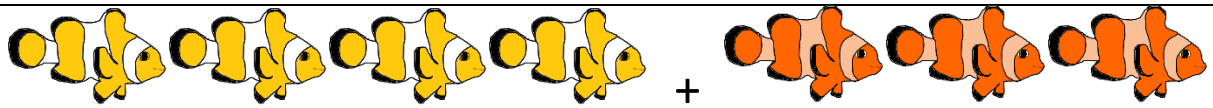

4 + 3 = 7

2) 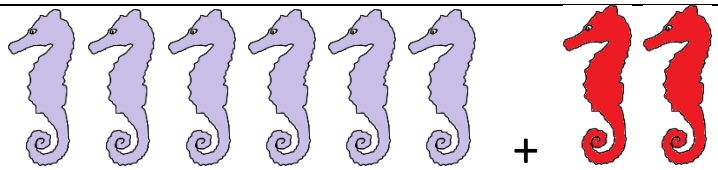

____ + ____ = _____

3) 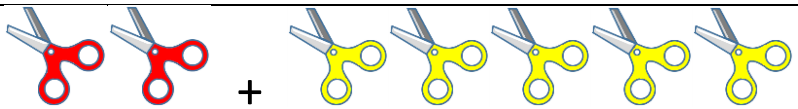

____ + ____ = _____

4) 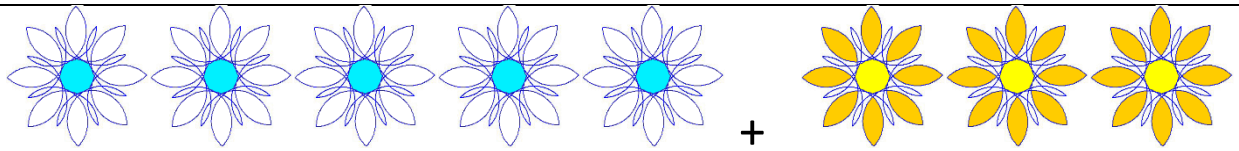

____ + ____ = _____

5) 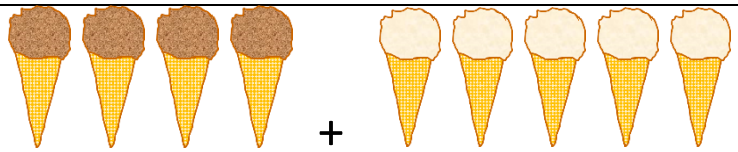

____ + ____ = _____

6) 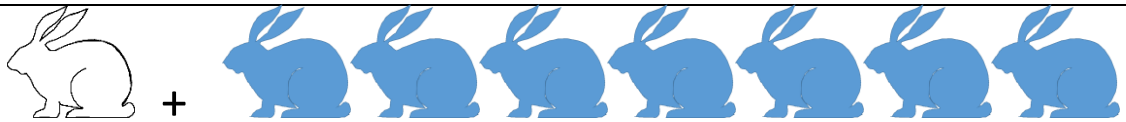

____ + ____ = _____

Free Math sheets, Math games and Math help
MATH-SALAMANDERS.COM

Name Date

ADDITION SENTENCES TO 10 SHEET 4 ANSWERS

1)

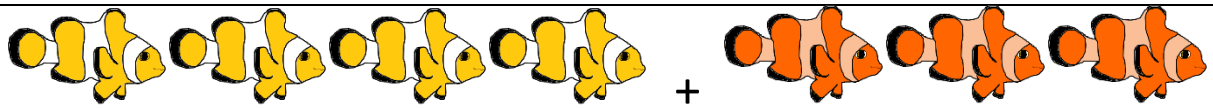

4 + 3 = 7

2)

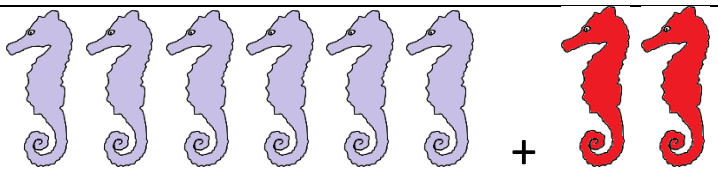

6 + 2 = 8

3)

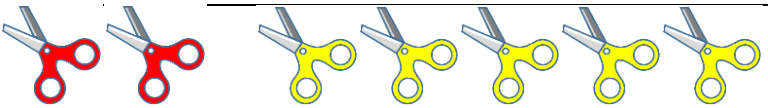

2 + 5 = 7

4)

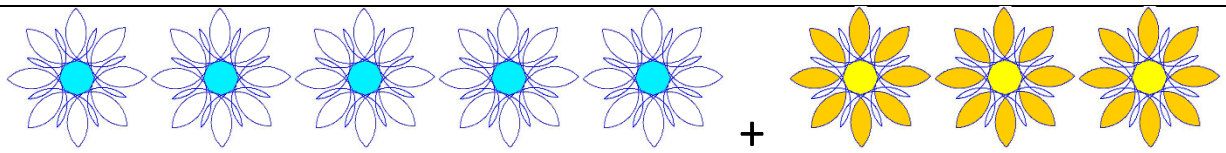

5 + 3 = 8

5)

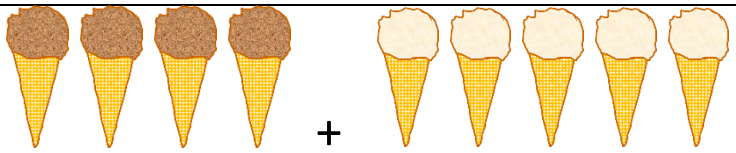

4 + 5 = 9

6)

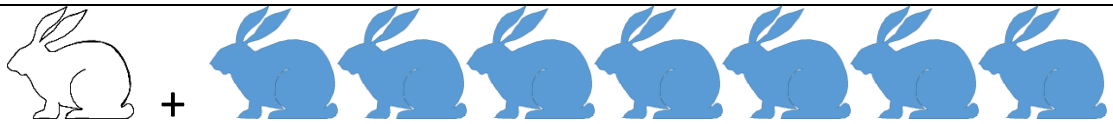

1 + 7 = 8

Free Math sheets, Math games and Math help
MATH-SALAMANDERS.COM