Name Date

ANGLE CLASSIFICATION 1

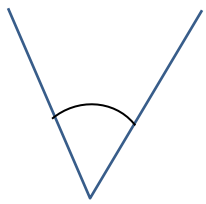	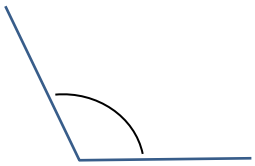	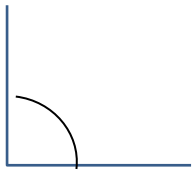	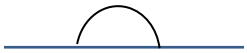	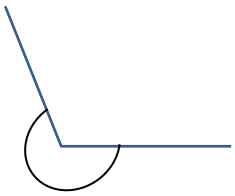
Acute < 90°	Obtuse > 90°	Right = 90°	Straight = 180°	Reflex >180°

For each angle, write down whether it is **right**, **acute**, **obtuse**, **reflex or straight**.

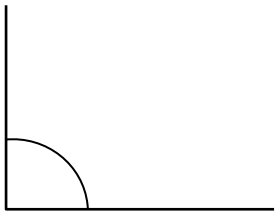 Angle:	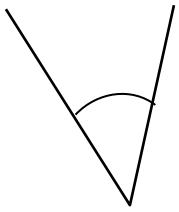 Angle:	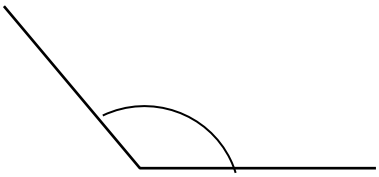 Angle:
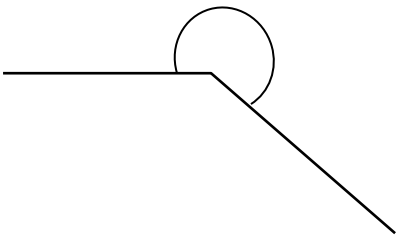 Angle:	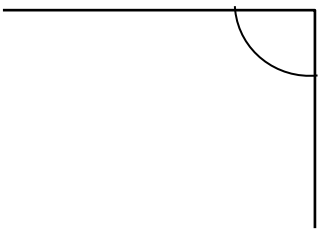 Angle:	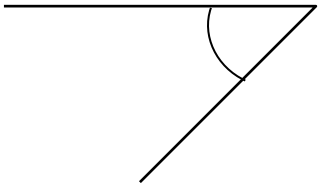 Angle:
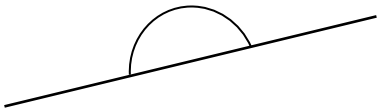 Angle:	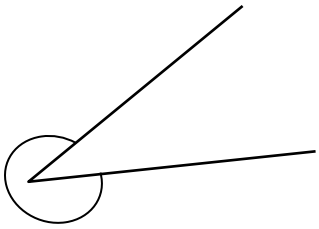 Angle:	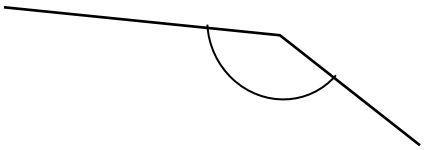 Angle:

Free Math Sheets, Math Games and Math Help
MATH-SALAMANDERS.COM

Name Date

ANGLE CLASSIFICATION 1 ANSWERS

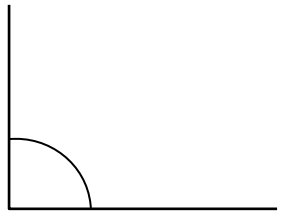 Angle: right	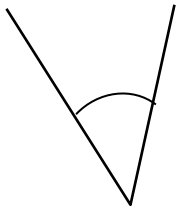 Angle: acute	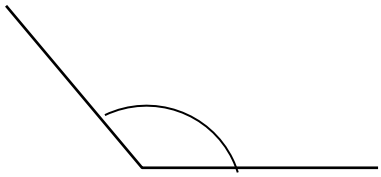 Angle: obtuse
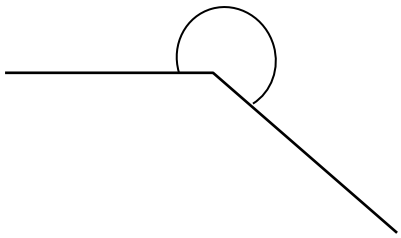 Angle: reflex	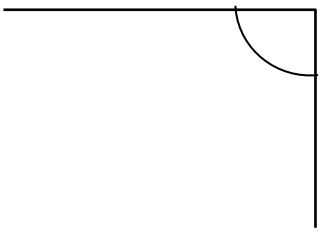 Angle: right	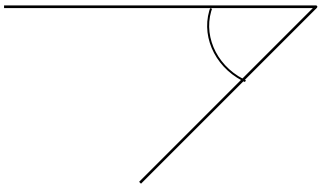 Angle: acute
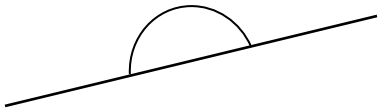 Angle: straight	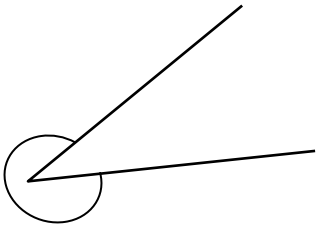 Angle: reflex	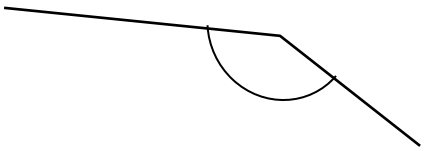 Angle: obtuse

Free Math Sheets, Math Games and Math Help
MATH-SALAMANDERS.COM