Name Date

COUNTING TO 10 SHEET 7

Count how many in each box.

1)	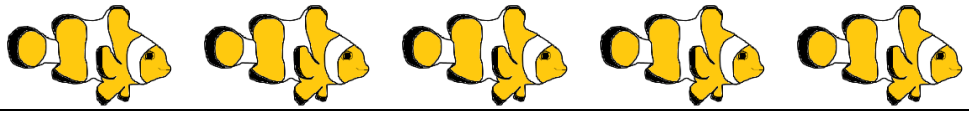	5
2)	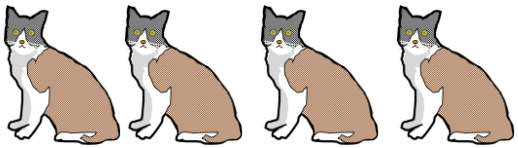	_____
3)	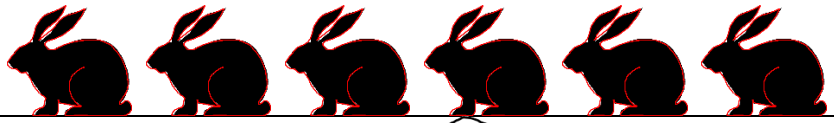	_____
4)	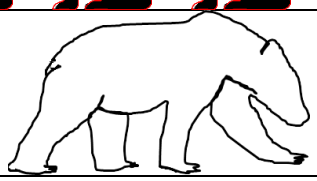	_____
5)	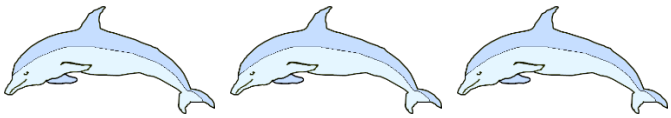	_____
6)	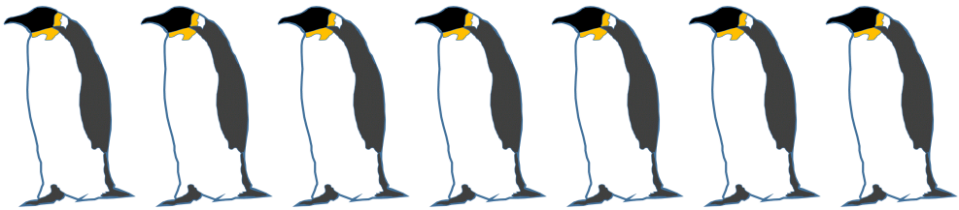	_____
7)	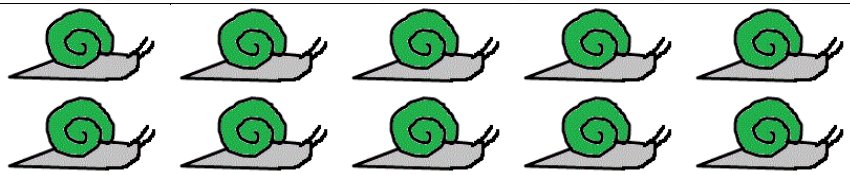	_____
8)	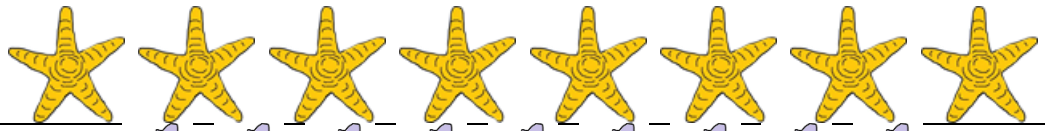	_____
9)	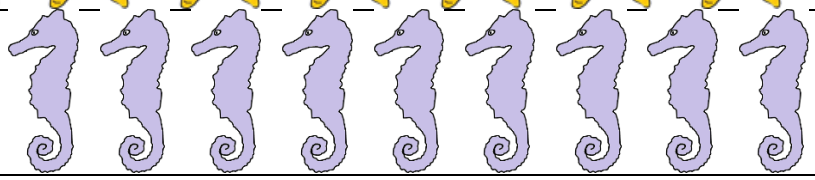	_____

Free Math sheets, Math games and Math help
MATH-SALAMANDERS.COM

Name Date

COUNTING TO 10 SHEET 7 ANSWERS

Count how many in each box.

1)	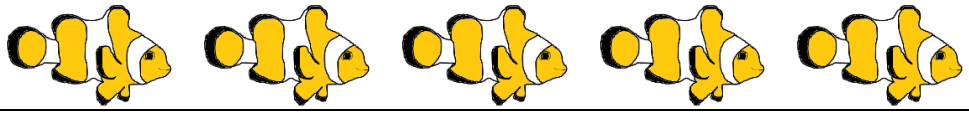	5
2)	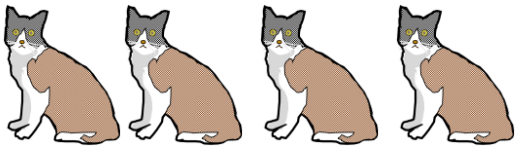	4
3)	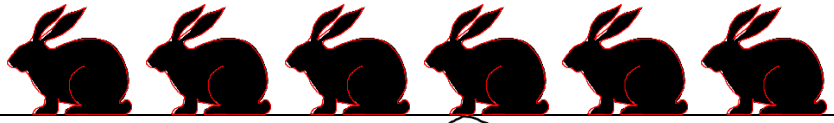	6
4)	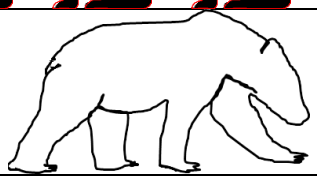	1
5)	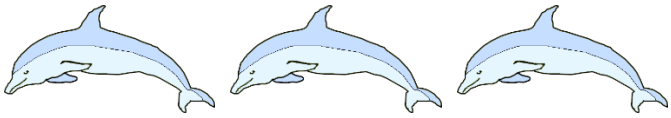	3
6)	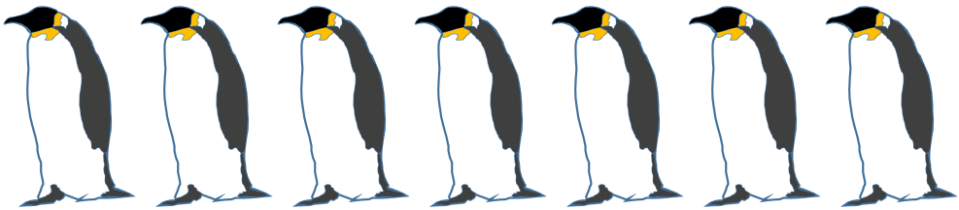	7
7)	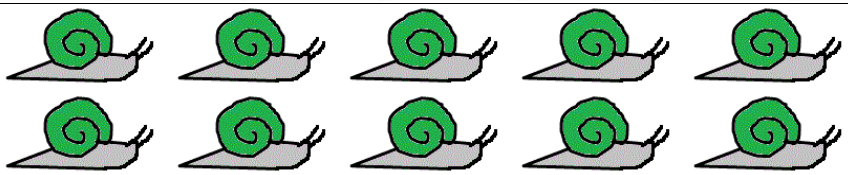	10
8)	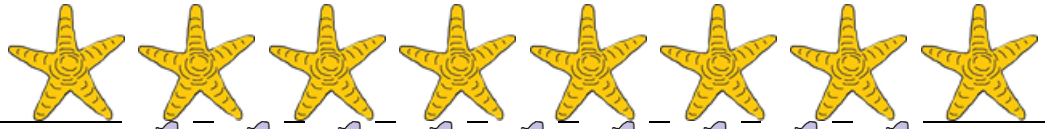	8
9)	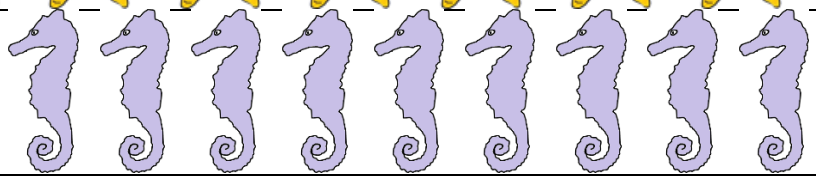	9

Free Math sheets, Math games and Math help
MATH-SALAMANDERS.COM