Compare fractions (same denominators)

Grade 2 Fractions Worksheet

Circle the fractions that are **GREATER**.

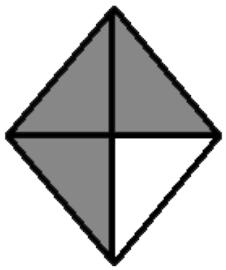

$\frac{3}{4}$

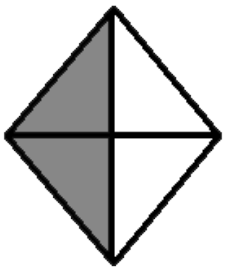

$\frac{2}{4}$

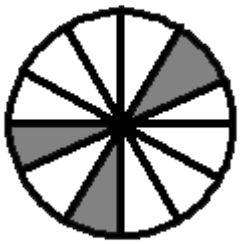

$\frac{3}{12}$

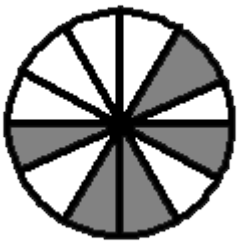

$\frac{5}{12}$

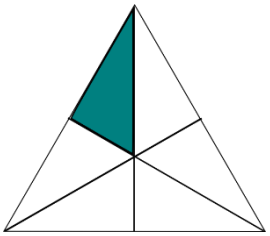

$\frac{1}{6}$

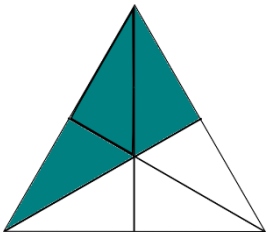

$\frac{3}{6}$

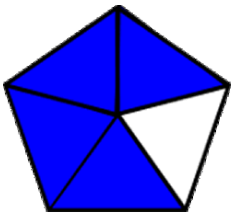

$\frac{4}{5}$

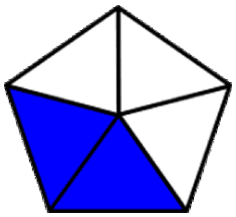

$\frac{2}{5}$

Circle the fractions that are **SMALLER**.

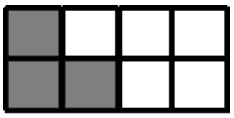

$\frac{3}{8}$

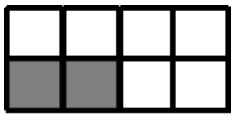

$\frac{2}{8}$

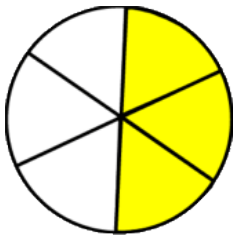

$\frac{3}{6}$

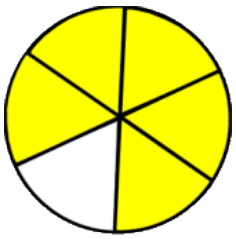

$\frac{5}{6}$

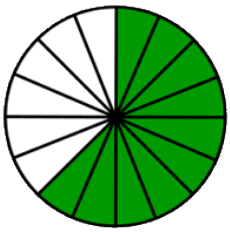

$\frac{10}{16}$

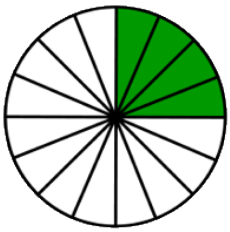

$\frac{4}{16}$

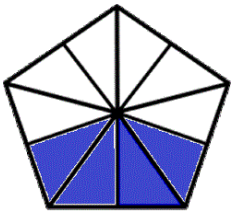

$\frac{4}{10}$

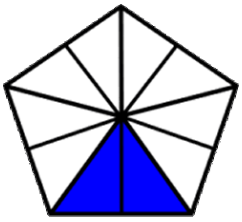

$\frac{2}{10}$

Answers

Circle the fractions that are **GREATER**.

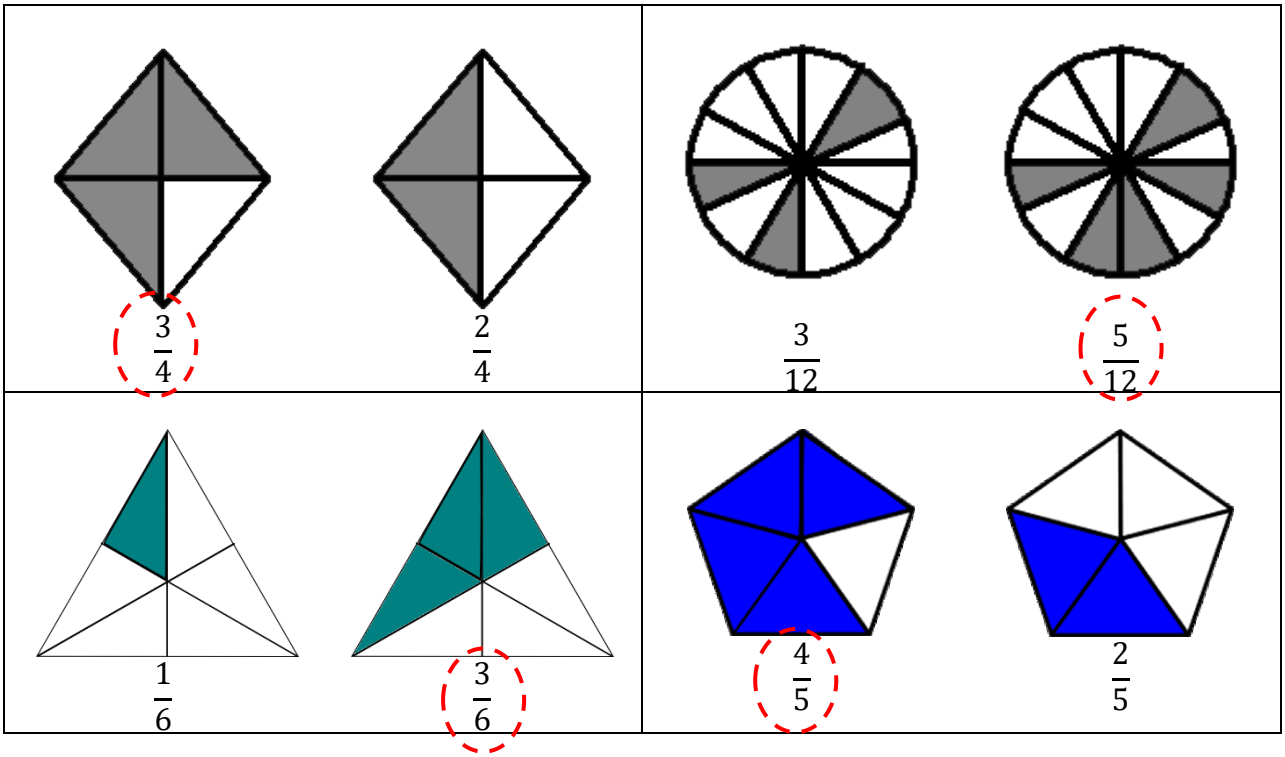

Circle the fractions that are **SMALLER**.

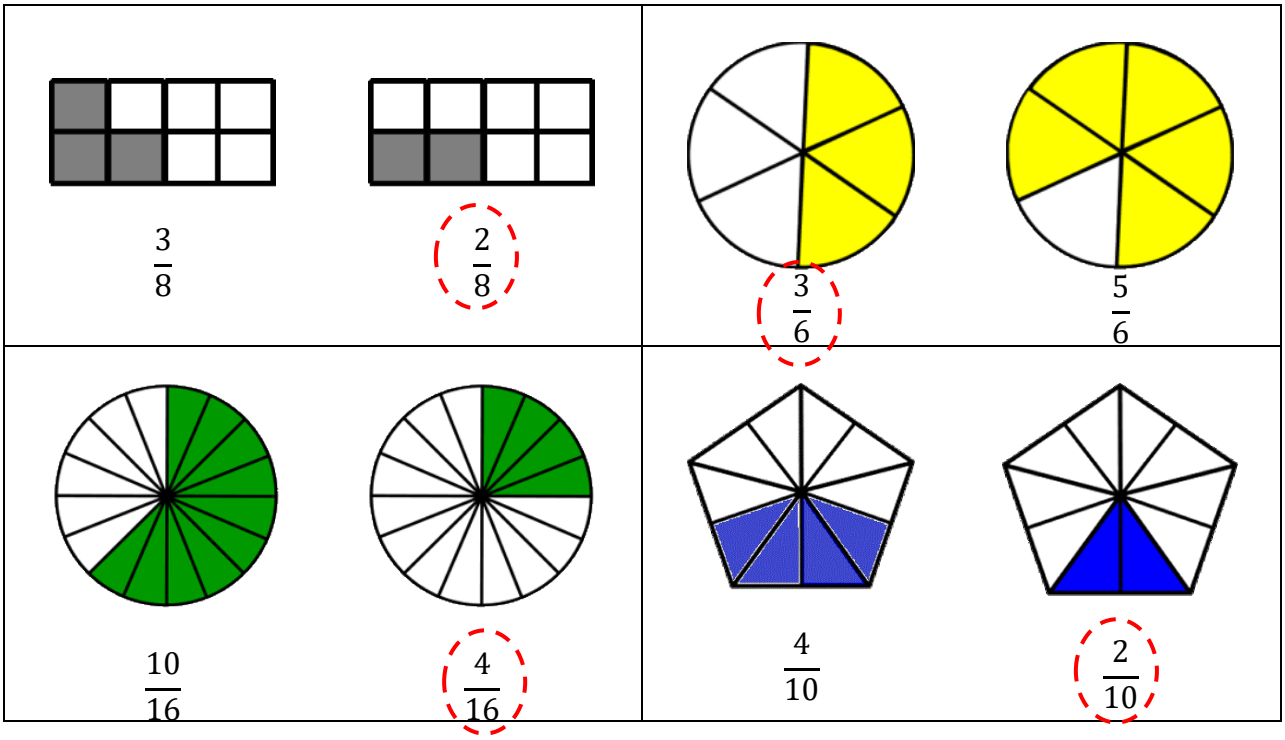