Name Date

MEASUREMENT MATCH 1

Match the objects with the correct measuring equipment. The first one is done for you.

the length of a pencil

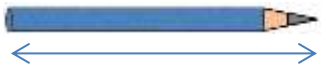

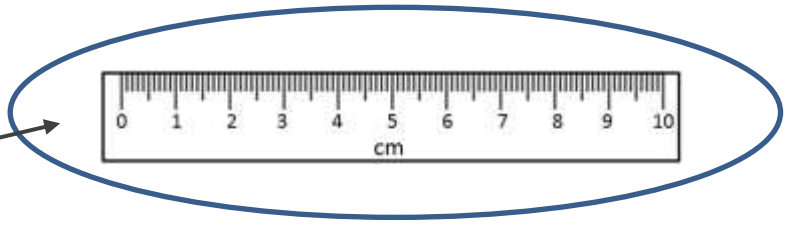

the amount of liquid in a cup

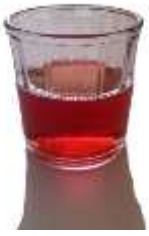

the amount of water in a bucket

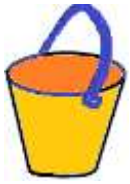

the weight of a calculator

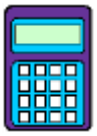

the height of a sand castle

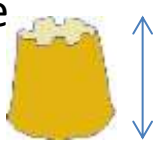

the weight of a shoe

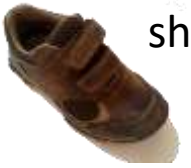

the length of a snail

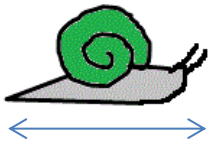

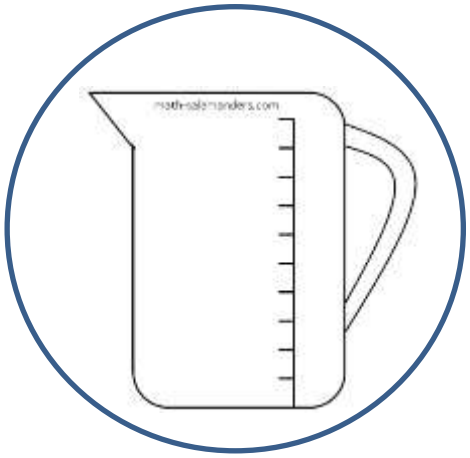

the weight of an apple

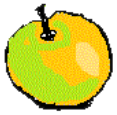

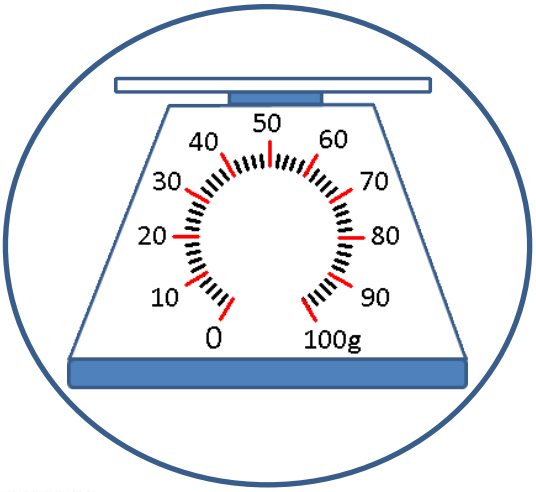

Free Math Sheets, Math Games and Math Help
MATH-SALAMANDERS.COM

Name Date

MEASUREMENT MATCH 1 ANSWERS

Match the objects with the correct measuring equipment. The first one is done for you.

the length of a pencil

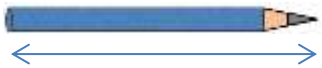

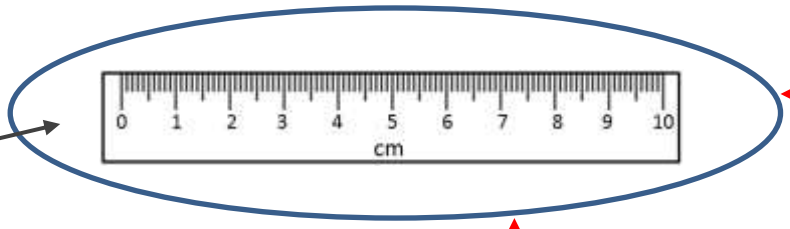

the amount of liquid in a cup

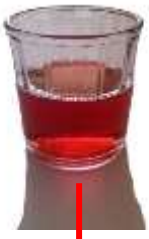

the amount of water in a bucket

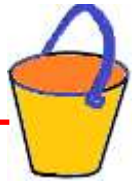

the weight of a calculator

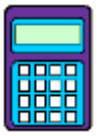

the height of a sand castle

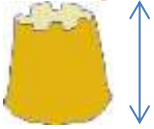

the weight of a shoe

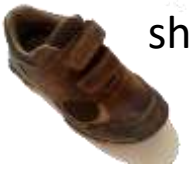

the length of a snail

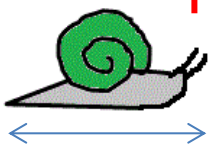

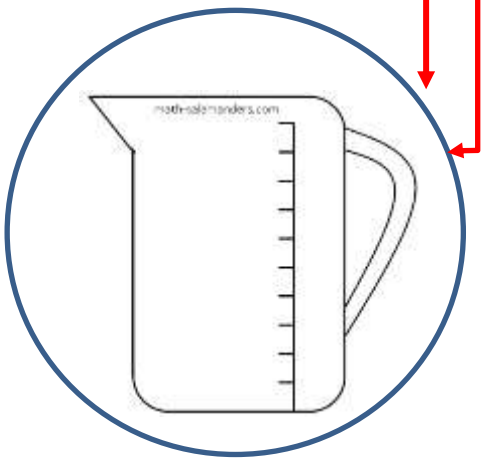

the weight of an apple

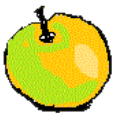

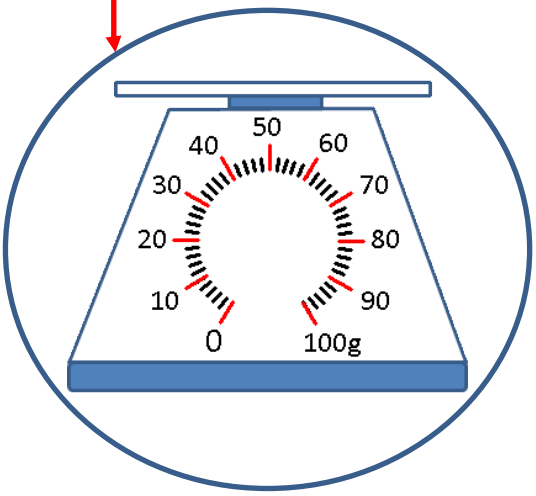

Free Math Sheets, Math Games and Math Help
MATH-SALAMANDERS.COM