Name Date

MONEY MATCH TO $1 SHEET 1

Draw a line to match the coins to the correct total of money.

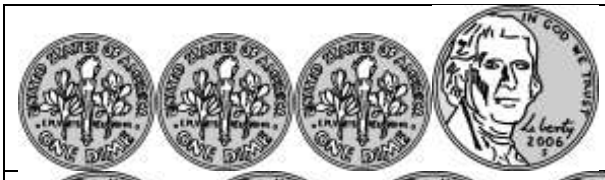	51¢
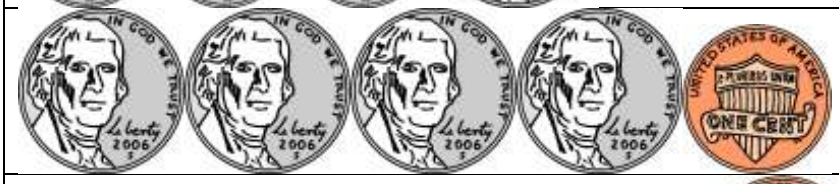	26¢
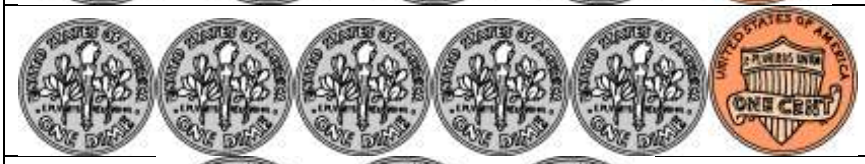	35¢
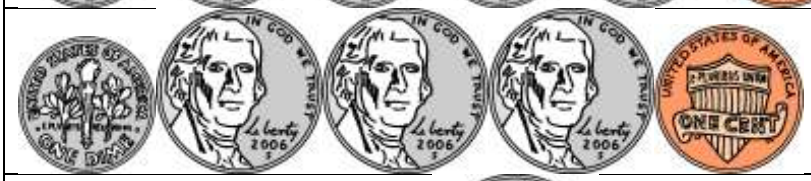	21¢
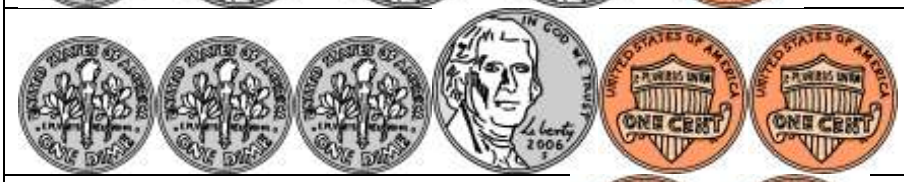	31¢
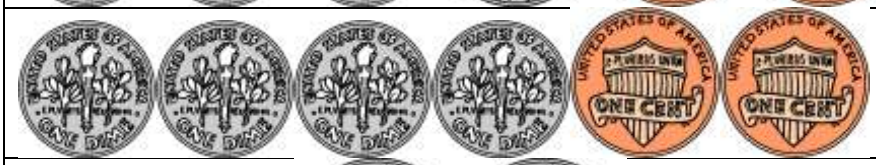	42¢
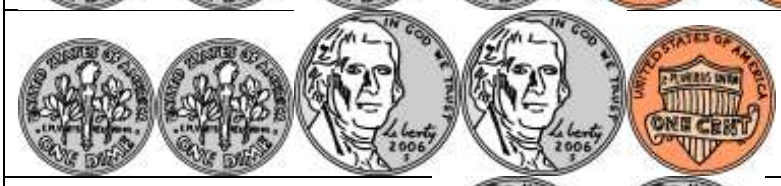	55¢
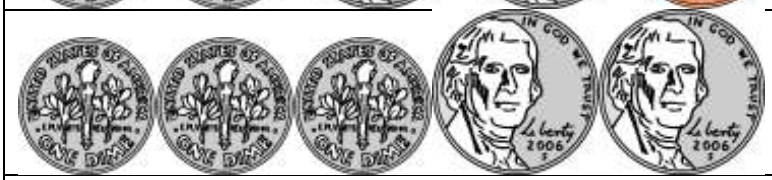	37¢
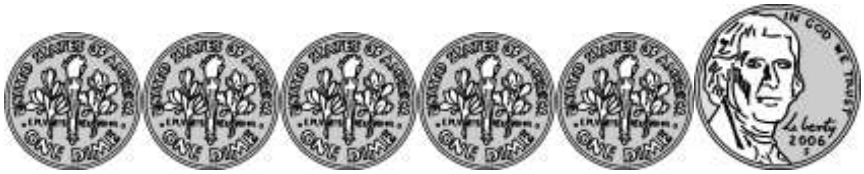	40¢

Name Date

MONEY MATCH TO $1 SHEET 1 ANSWERS

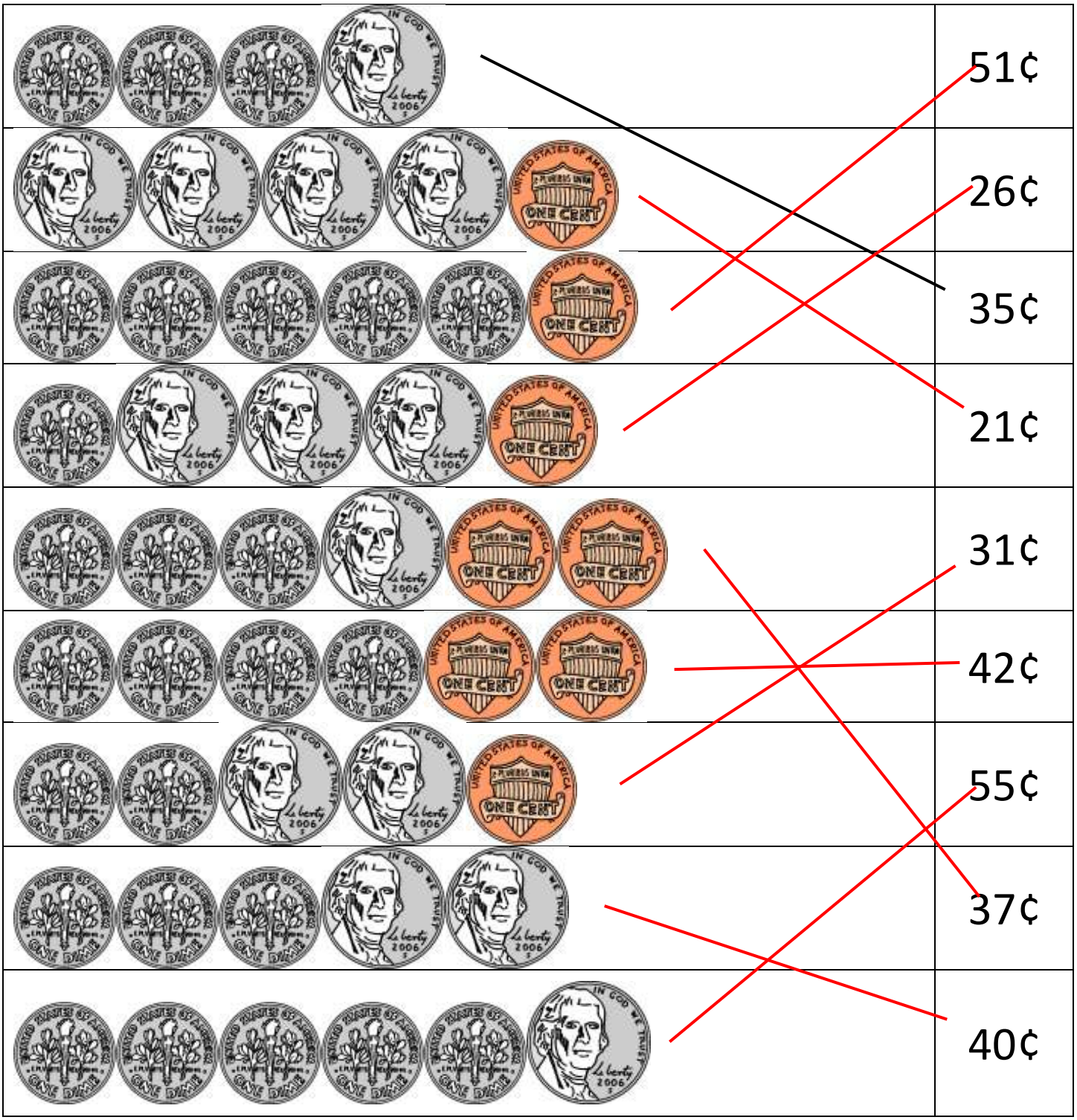