Reading a Venn Diagram

Name:

Use the diagram to solve each problem.

1)

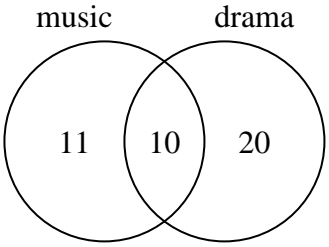

The diagram below shows the classes students are taking.

How many students are taking drama?

2)

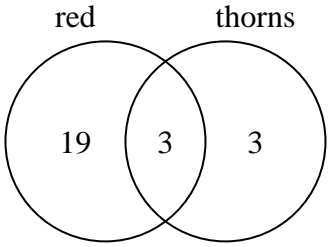

The diagram below shows the attributes of flowers in a flower shop.

How many flowers only had thorns?

3)

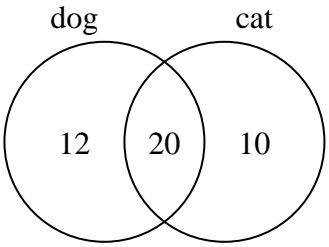

The diagram below shows the pets students in a class owned.

How many people had a dog?

4)

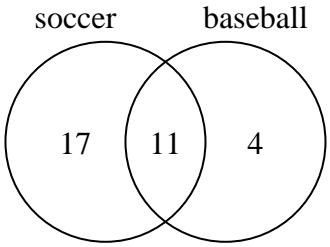

The diagram below shows the sports people watched.

How many people watched baseball?

5)

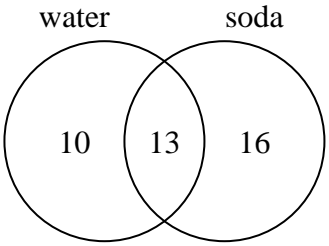

The diagram below shows the drinks people consumed at the football game.

How many people drank water?

6)

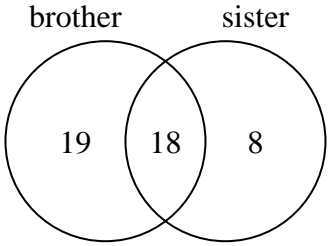

The diagram below shows the gender of students siblings.

How many students had a sister?

Answers

1. _____
2. _____
3. _____
4. _____
5. _____
6. _____

1-6	83	67	50	33	17	0

Reading a Venn Diagram

Name: **Answer Key**

Use the diagram to solve each problem.

1)

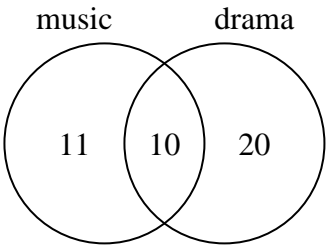

The diagram below shows the classes students are taking.

How many students are taking drama?

2)

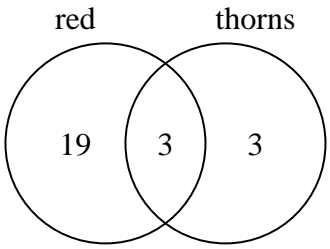

The diagram below shows the attributes of flowers in a flower shop.

How many flowers only had thorns?

3)

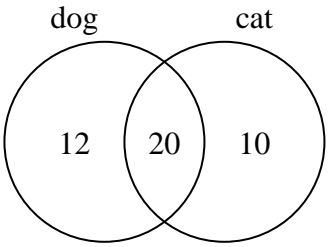

The diagram below shows the pets students in a class owned.

How many people had a dog?

4)

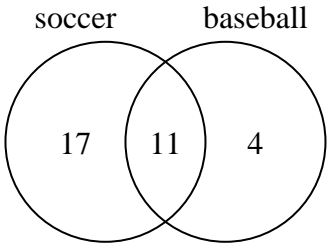

The diagram below shows the sports people watched.

How many people watched baseball?

5)

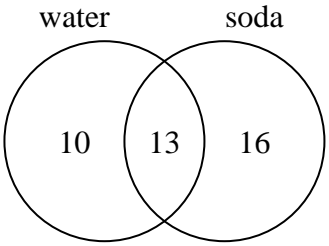

The diagram below shows the drinks people consumed at the football game.

How many people drank water?

6)

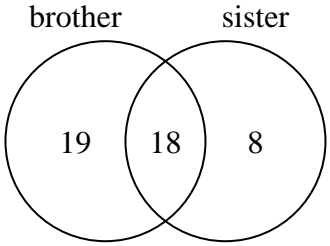

The diagram below shows the gender of students siblings.

How many students had a sister?

Answers

1. **30**
2. **3**
3. **32**
4. **15**
5. **23**
6. **26**

1-6	83	67	50	33	17	0